testbase

# Ratio & Proportion

**Year 6**

Solving problems

(6R1/6R4)

© 2019 Testbase

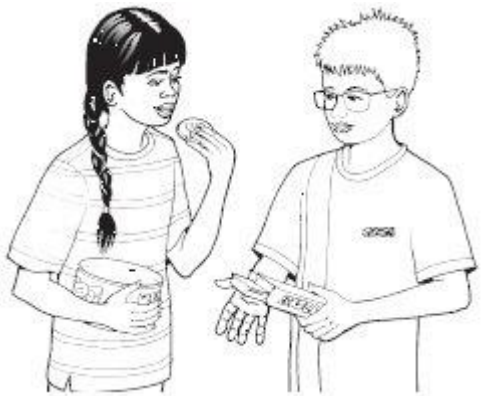

Sapna and Robbie have some biscuits.

Altogether they have **14** biscuits.

Sapna has **2 more** biscuits than Robbie.

How many biscuits do Sapna and Robbie each have?

**Sapna** _____ **Robbie** _____

© 2019 Testbase

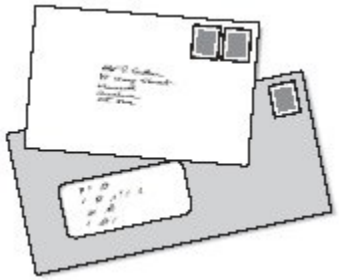

Two letters have a total weight of **120 grams**

One letter weighs **twice as much** as the other

Write the weight of the **heavier** letter.

g

© 2019 Testbase

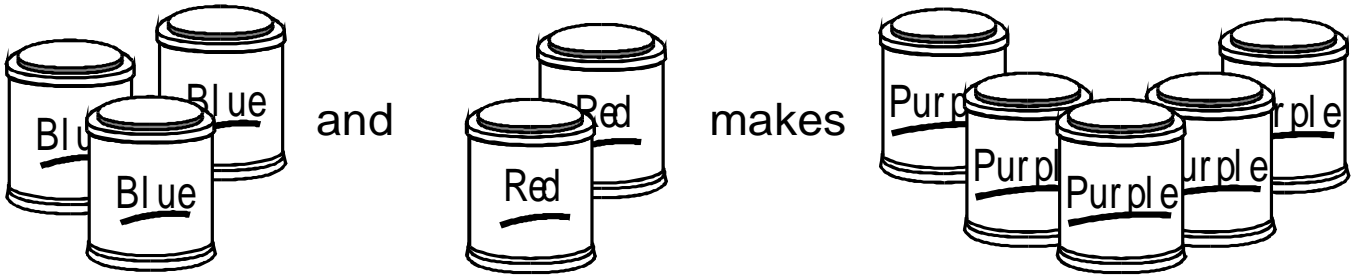

Purple paint is made by mixing blue and red paint.

Use the picture to work out the missing numbers.

For **25 tins** of purple paint

you need ..... tins of blue paint and ..... tins of red paint

© 2019 Testbase

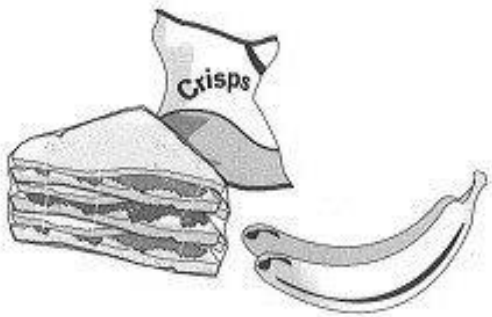

David and his friends prepare a picnic.

Each person at the picnic will get:

**3** sandwiches
**2** bananas
**1** packet of crisps

The children pack **45** sandwiches.

How many **bananas** do they pack?

© 2019 Testbase

Toy building kits come in three sizes.

The **ratio** of **bricks** to **doors** is the **same** in each pack.

How many doors are there in a standard pack?

| | |
|---|---|
| 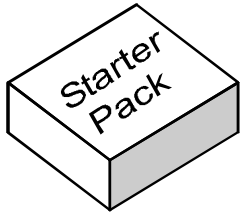  | 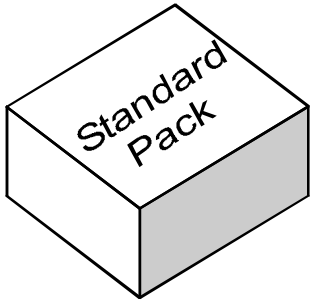  |
| 30 bricks<br><br>2 doors | 90 bricks<br><br>..... doors |

© 2019 Testbase

Work out how many **bricks** there are in a Super pack.

| | |
|---|---|
| 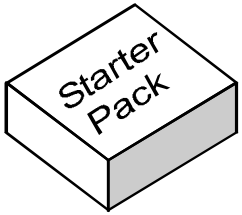  | 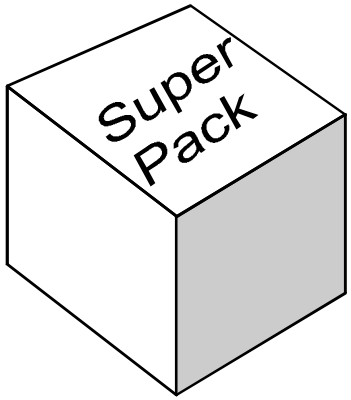  |
| 30 bricks<br><br>2 doors | ..... bricks<br><br>11 doors |

© 2019 Testbase

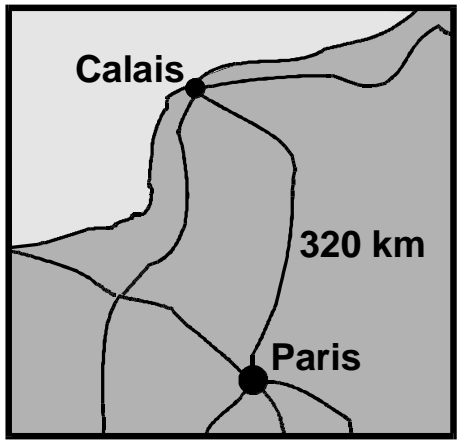

Here is a map of part of France.

The map shows that the distance from Calais to Paris is **320 kilometres.**

**5 miles** is approximately **8 kilometres.**

Use these facts to calculate the approximate distance in **miles** from Calais to Paris.

© 2019 Testbase

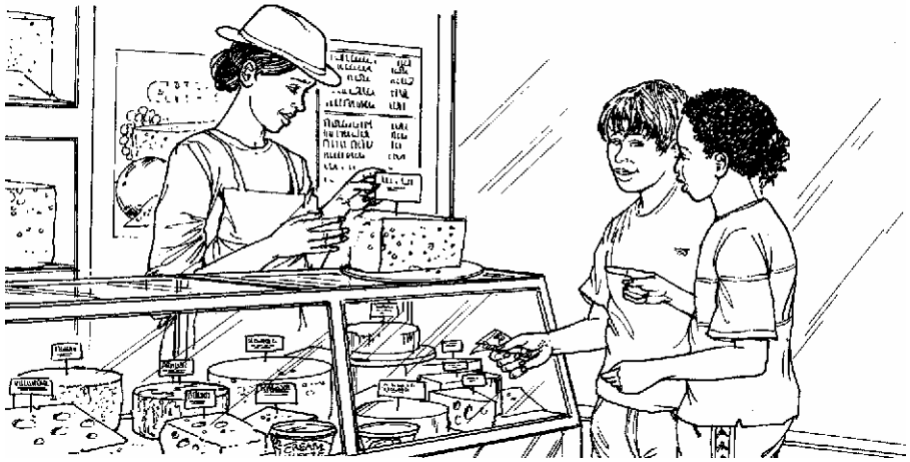

Cheddar cheese costs £7.50 for 1kg

Marie buys 200 grams of cheddar cheese.

How much does she pay?

£

© 2019 Testbase

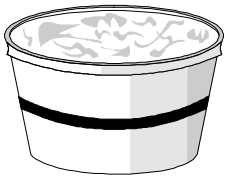

Cream cheese costs £3.60 for 1kg.

Robbie buys a pot of cream cheese for 90p.

How many grams of cream cheese does he buy?

© 2019 Testbase

## Answers part 1

- How many biscuits do Sapna and Robbie each have? = Sapna - 8
  Robbie – 6
- Write the weight of the **heavier** letter = 80g
- For **25 tins** of purple paint you need 15 tins of blue paint and 10 tins of red paint
- How many **bananas** do they pack? = 30 bananas
- How many doors are there in a standard pack? = 6
- Work out how many **bricks** there are in a Super pack = 165
- Use these facts to calculate the approximate distance in **miles** from Calais to Paris = 200
- How much does she pay? = £1.50
- How many grams of cream cheese does he buy? = 250g

© 2019 Testbase