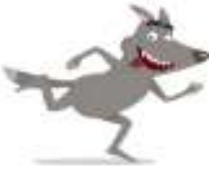

What time is it Mr Wolf?

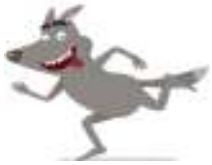

Draw the hands on the clocks for Mr Wolf.

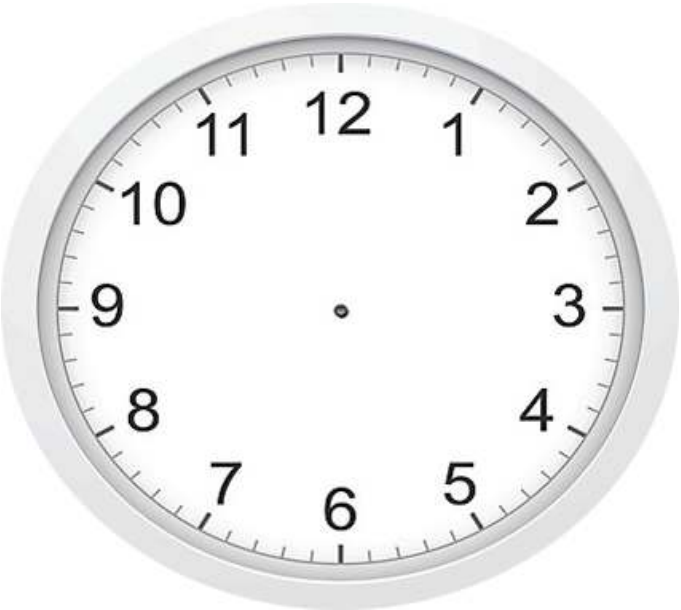

1 o'clock

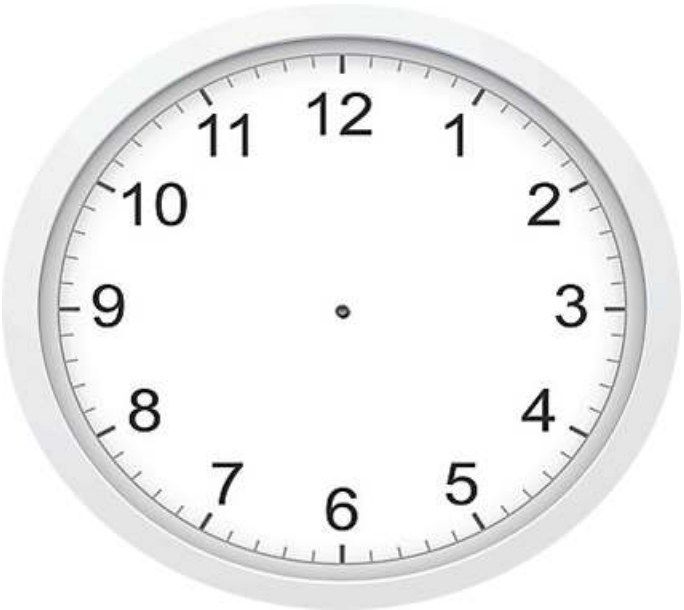

5 o'clock

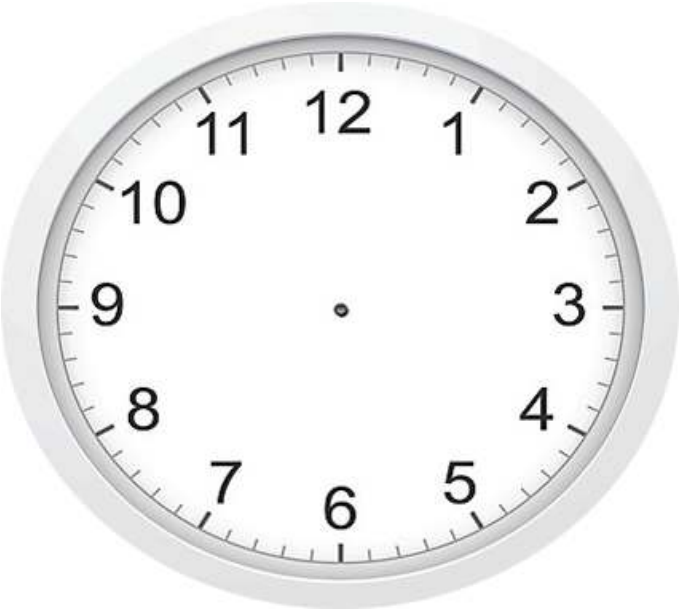

6 o'clock

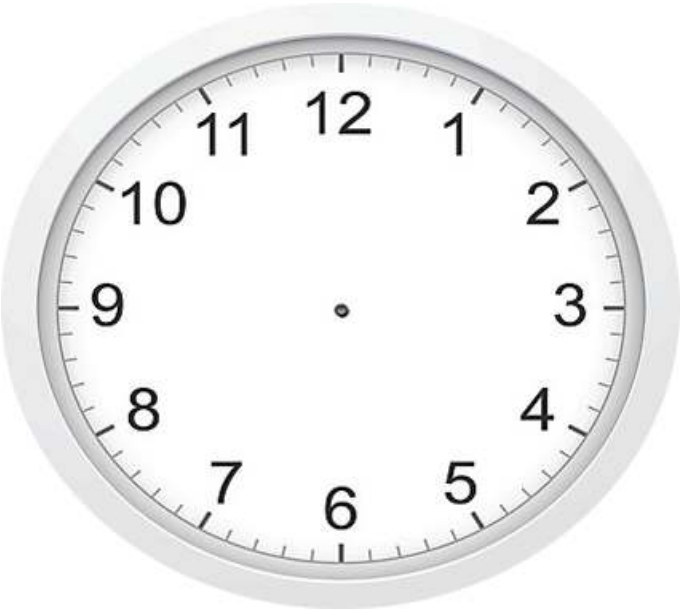

11 o'clock

For more fantastic resources visit us at www.purplemash.com or follow us on Social Media
Twitter: @2simplesoftware and Facebook: https//www.facebook.com/2Simpleuk/

Draw the right times on the clocks for Mr Wolf.

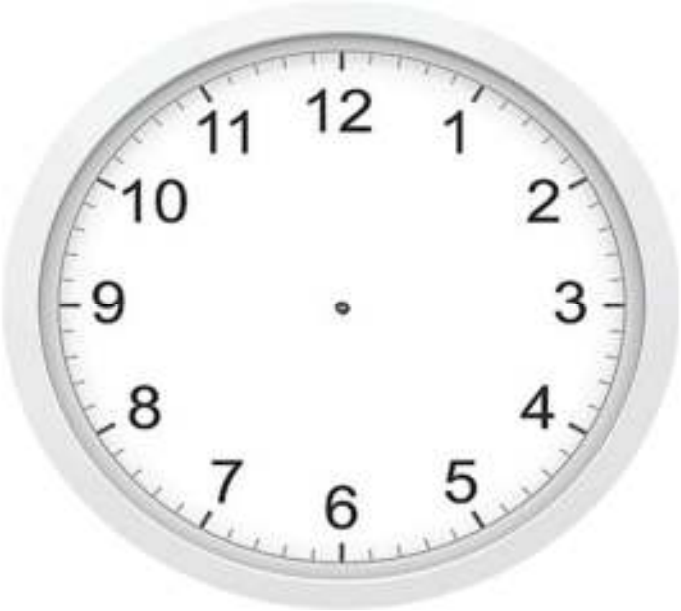

1 o'clock

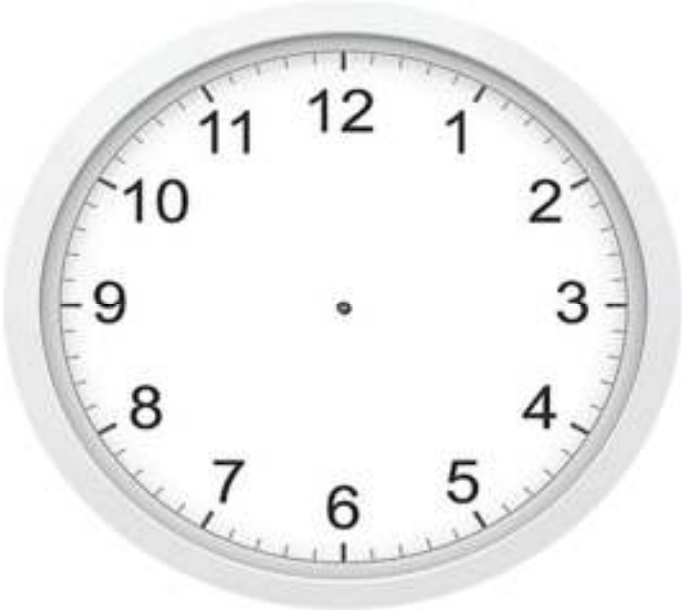

5 o'clock

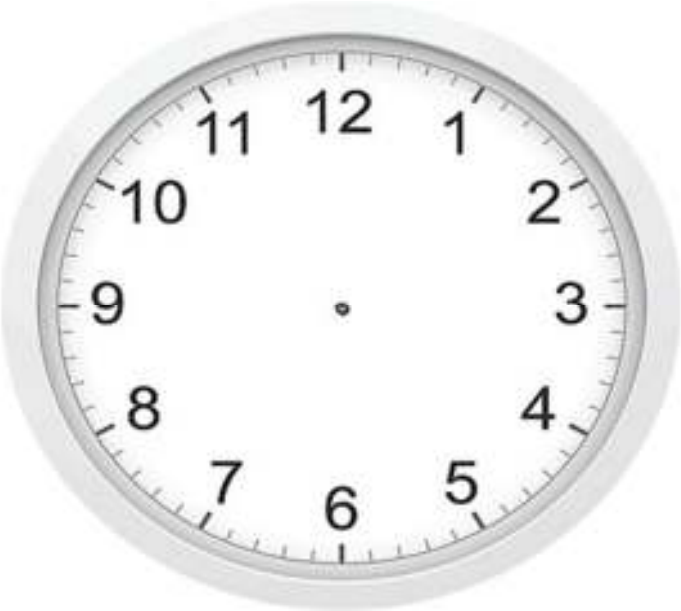

2 o'clock

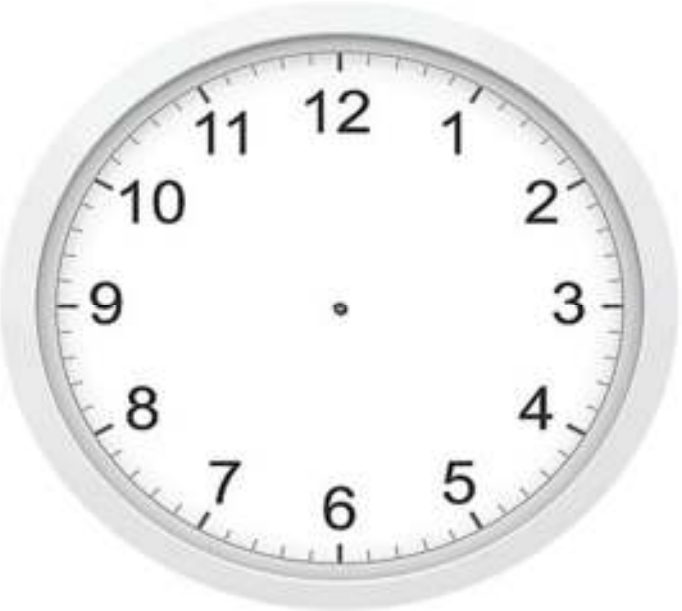

9 o'clock

For more fantastic resources visit us at www.purplemash.com or follow us on Social Media
Twitter: @2simplesoftware and Facebook: https//www.facebook.com/2Simpleuk/