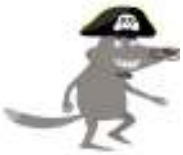

What time is it Mr Wolf?

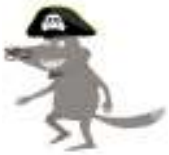

Draw the hands on the clocks for Mr Wolf.

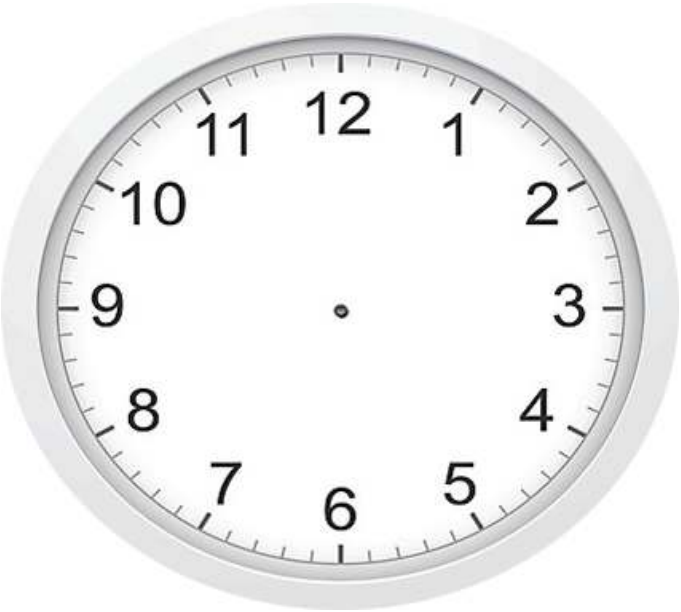

half past 2

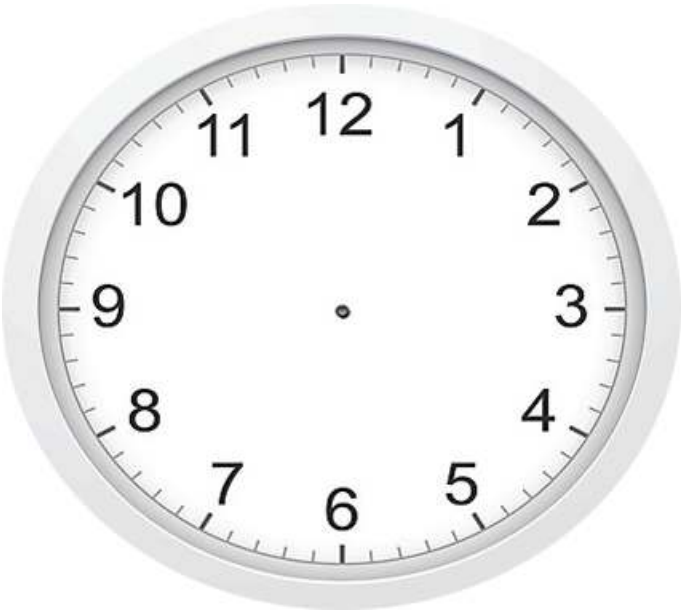

half past 5

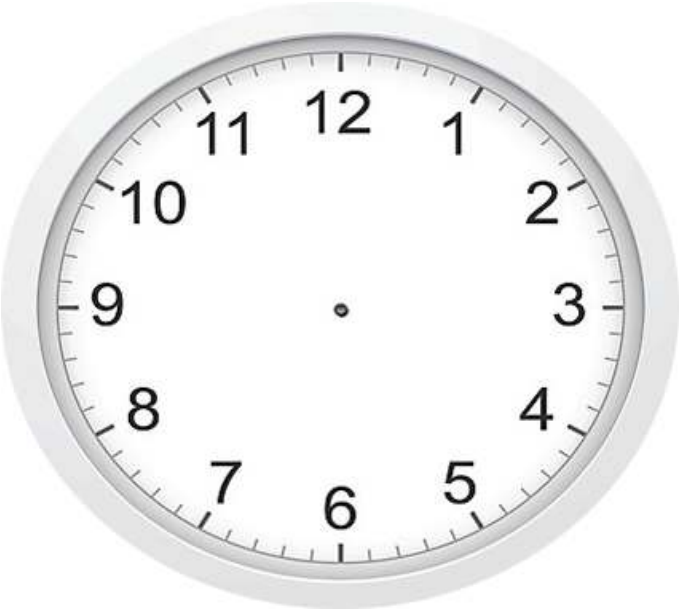

half past 7

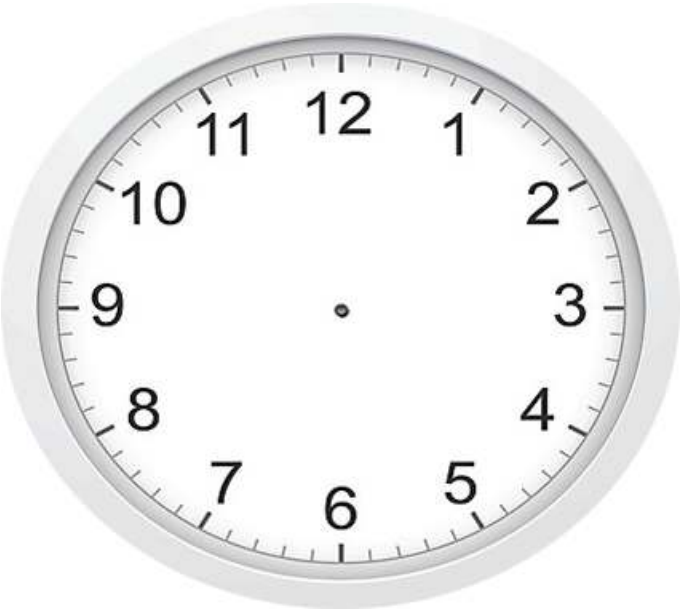

half past 10

For more fantastic resources visit us at www.purplemash.com or follow us on Social Media
Twitter: @2simplesoftware and Facebook: https//www.facebook.com/2Simpleuk/

Draw the right times on the clocks for Mr Wolf.

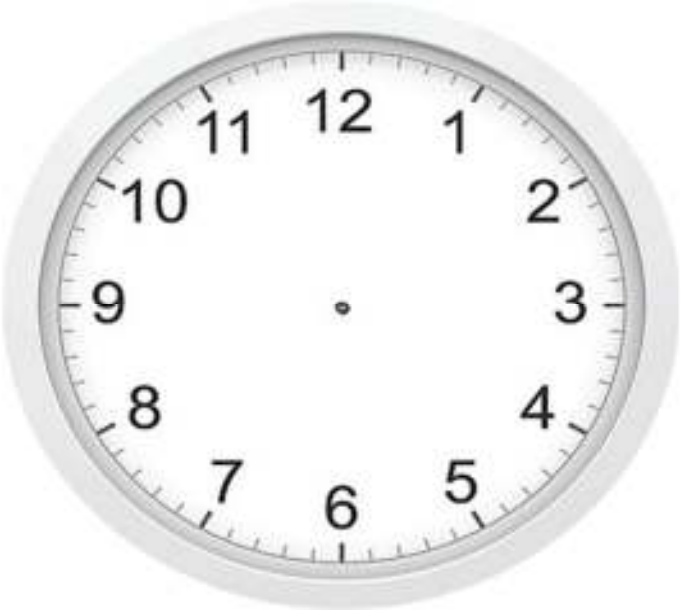

half past 12

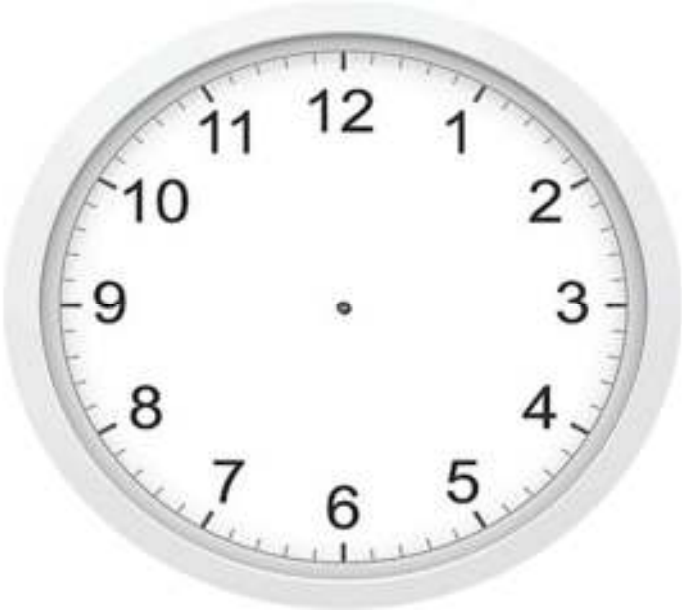

half past 9

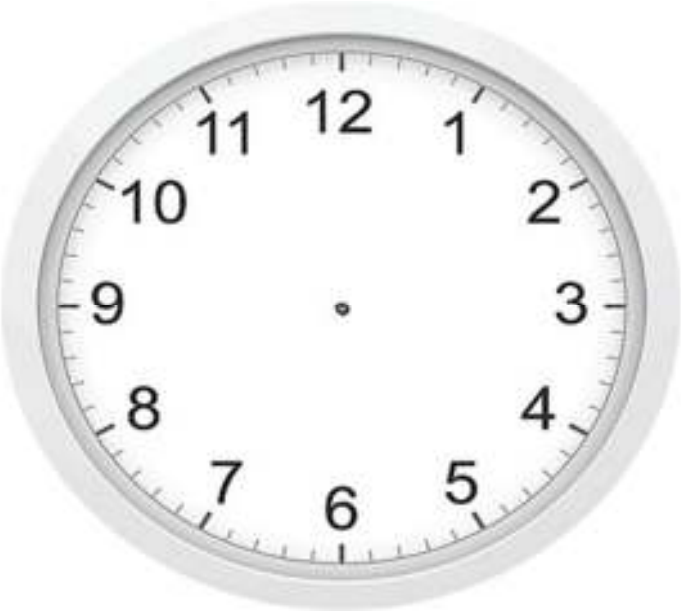

half past 11

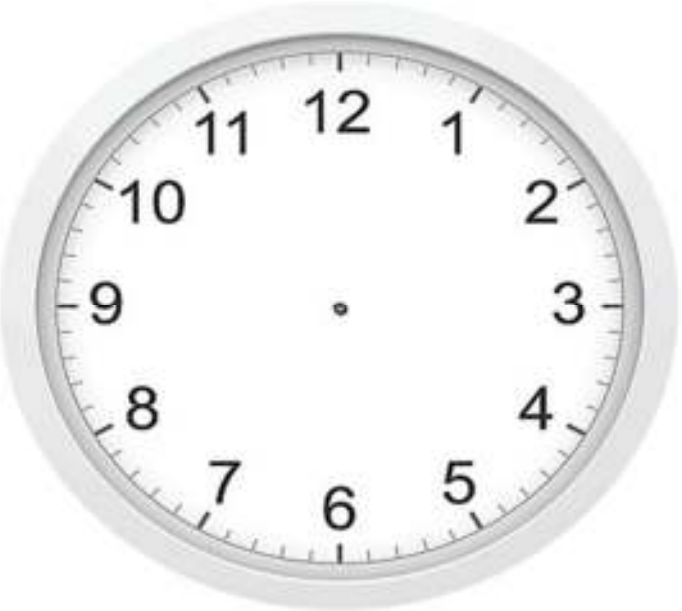

half past 3

For more fantastic resources visit us at www.purplemash.com or follow us on Social Media
Twitter: @2simplesoftware and Facebook: https//www.facebook.com/2Simpleuk/